Name: _____

Instructions: Define photosynthesis & respiration in the boxes below. Then, illustrate and label the photosynthesis & respiration equations. Be sure to include the '+' sign & arrows!

Photosynthesis:

_____ _____ _____ _____

Respiration:

_____ _____ _____ _____ _____

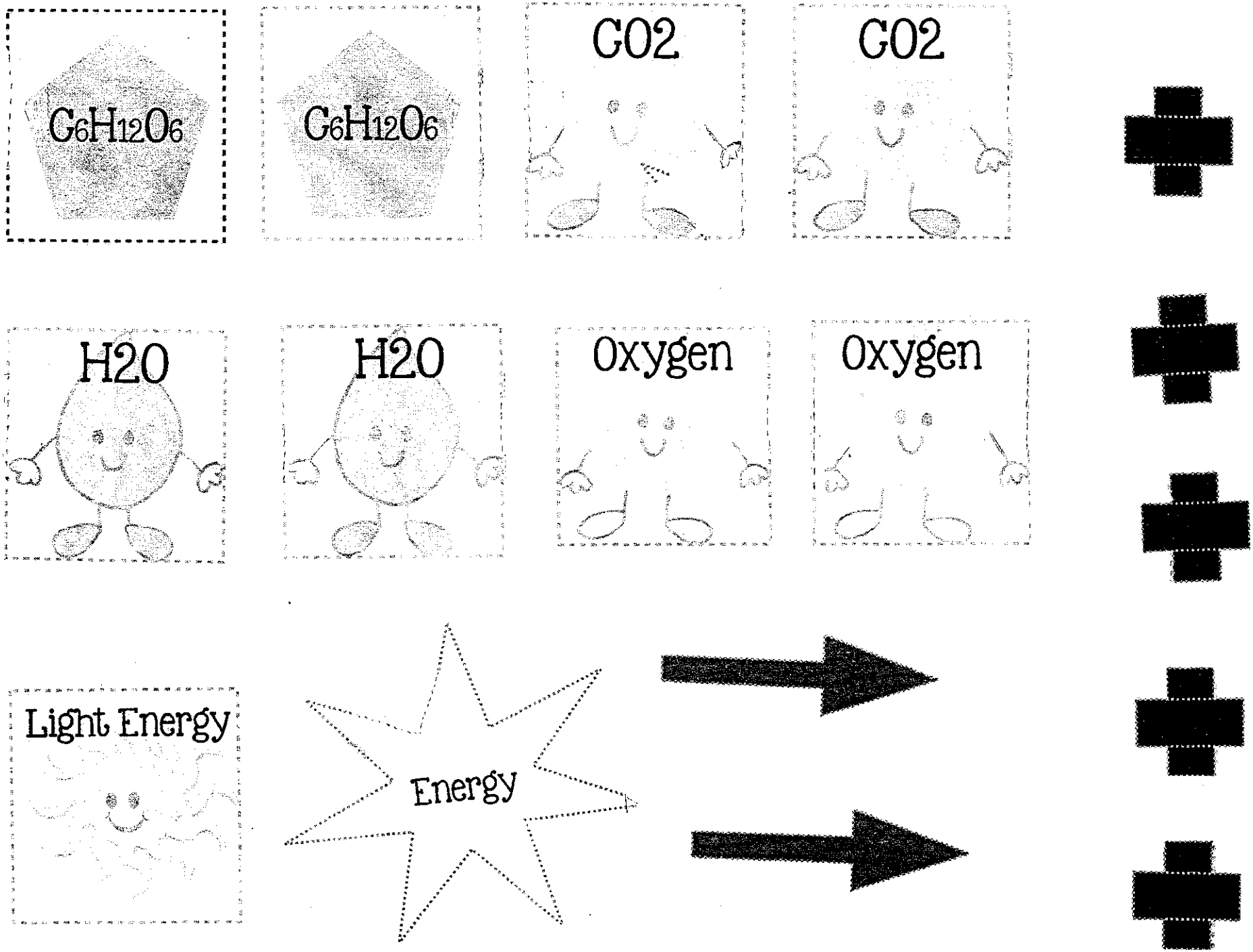
$C_6H_{12}O_6$
$C_6H_{12}O_6$
CO2
CO2
H20
H20
Oxygen
Oxygen
Light Energy
Energy